K8Worksheets

Measuring Weight - Metric Units

WS #2

Measure the weight of each object.

1)

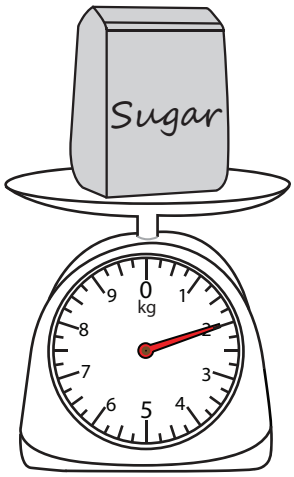

_____ kg

2)

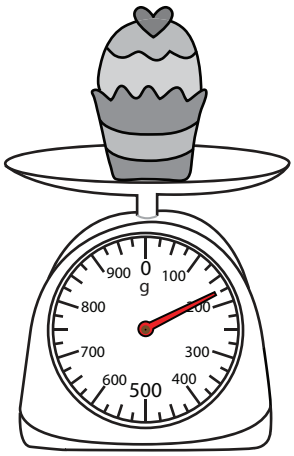

_____ g

3)

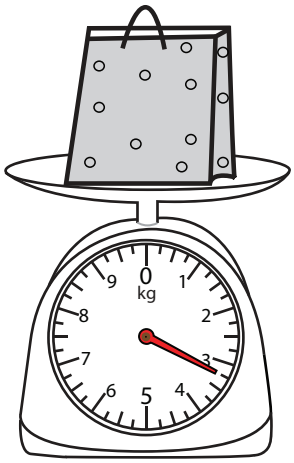

_____ kg

4)

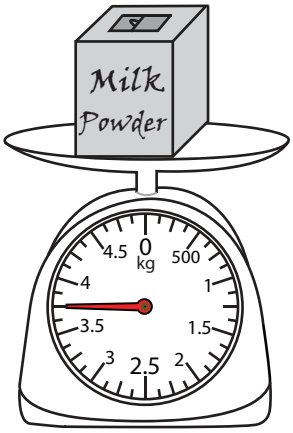

_____ kg

5)

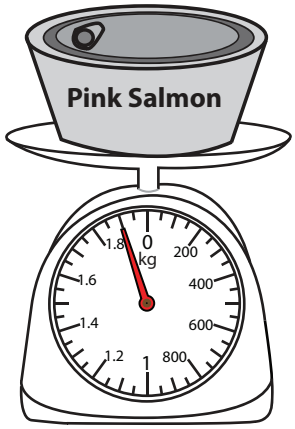

_____ kg

6)

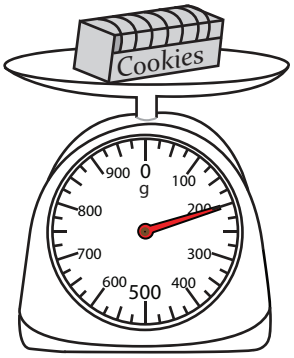

_____ g

7)

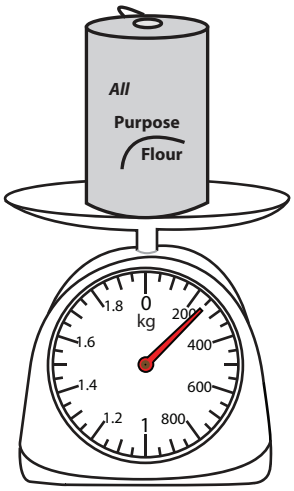

_____ g

8)

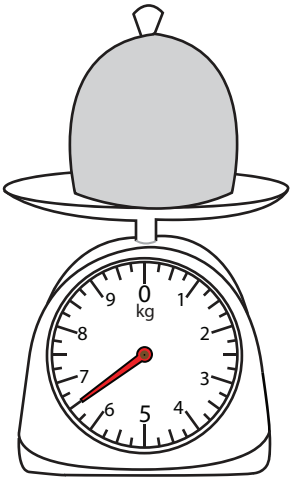

_____ kg

9)

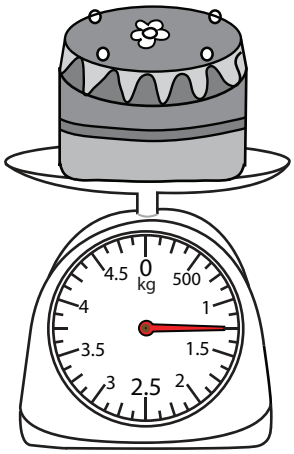

_____ kg

© k8worksheets.com