


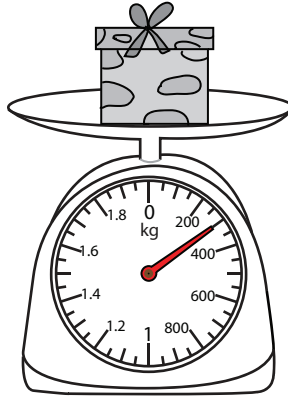
Measure the weight of each object.

1)




_____ g

2)




_____ g

3)




_____ g

4)




_____ kg

5)




_____ g

6)




_____ g

7)




_____ kg

8)



_____ kg

9)



_____ kg