K8Worksheets

Measuring Weight - Customary Units

WS #2

Measure the weight of each object.

1)

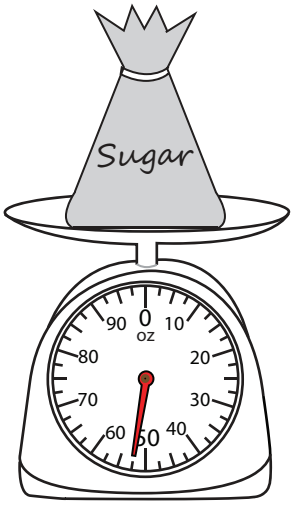

_____ oz

2)

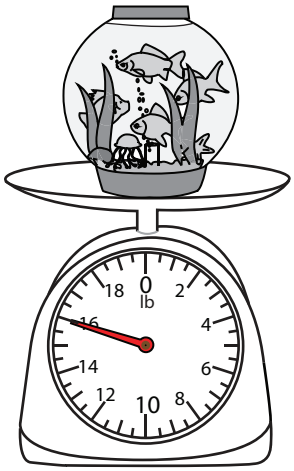

_____ lb

3)

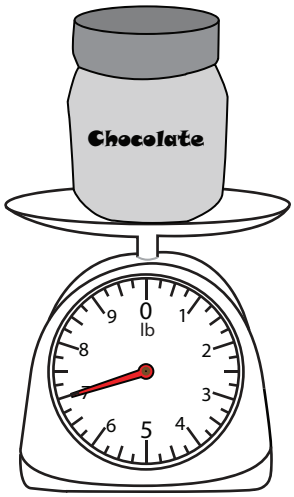

_____ lb

4)

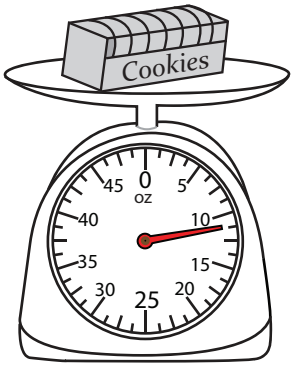

_____ oz

5)

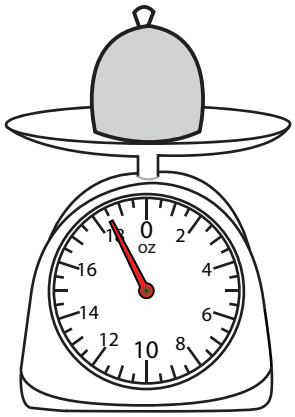

_____ oz

6)

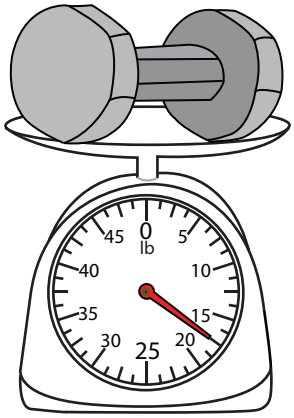

_____ lb

7)

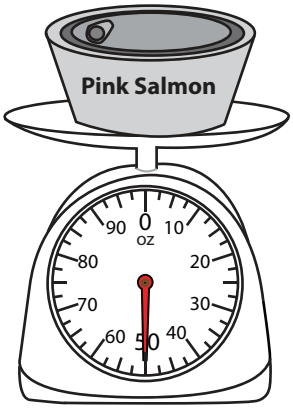

_____ oz

8)

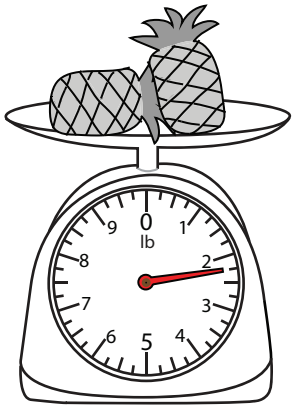

_____ lb

9)

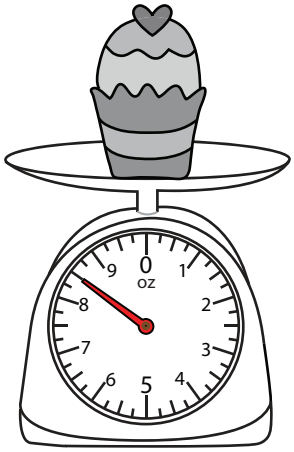

_____ oz

© k8worksheets.com