Reading Thermometers

Write the temperature shown on each thermometer.

1)

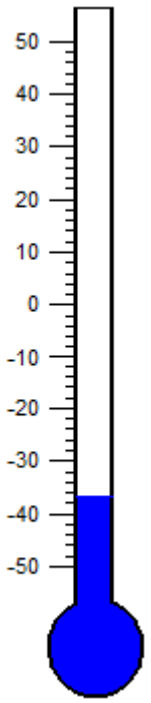

_____ °F

2)

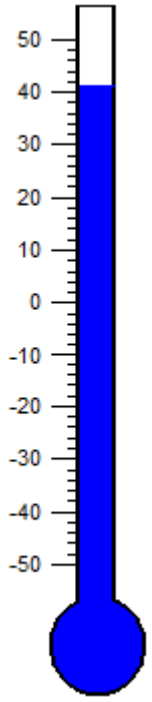

_____ °F

3)

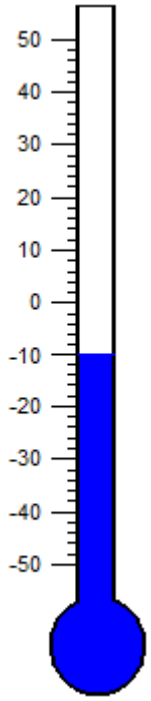

_____ °F

4)

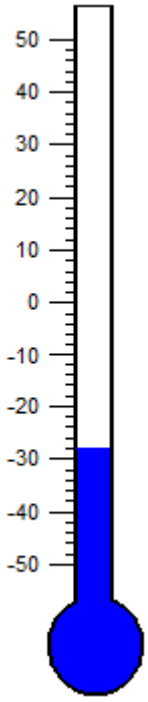

_____ °F

5)

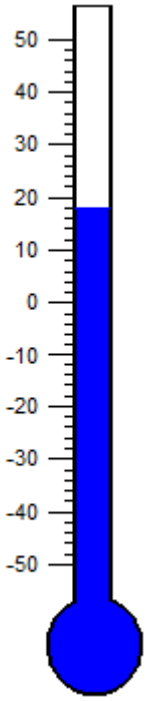

_____ °F

6)

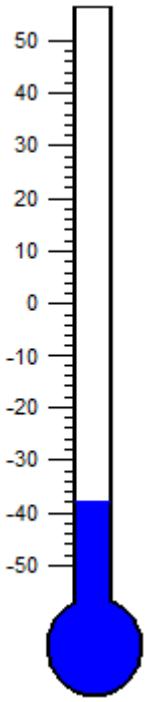

_____ °F

7)

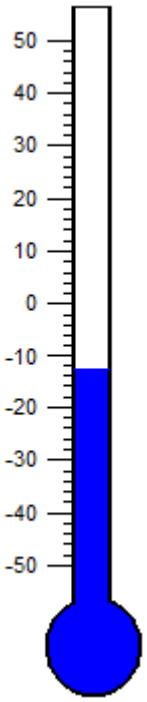

_____ °F

8)

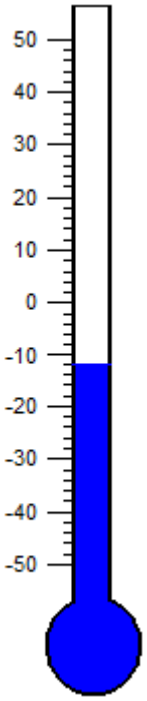

_____ °F

9)

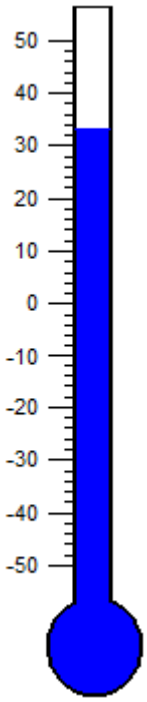

_____ °F

10)

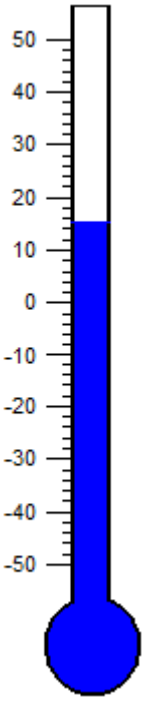

_____ °F

© k8worksheets.com