Reading Thermometers

Write the temperature shown on each thermometer.

1)

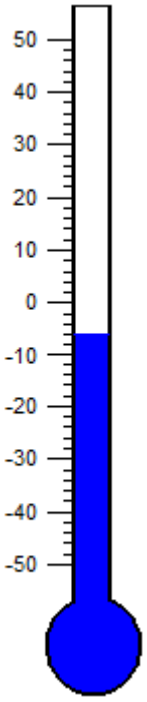

_____ °C

2)

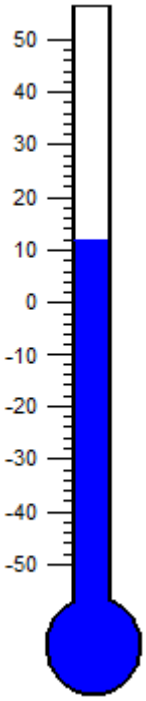

_____ °C

3)

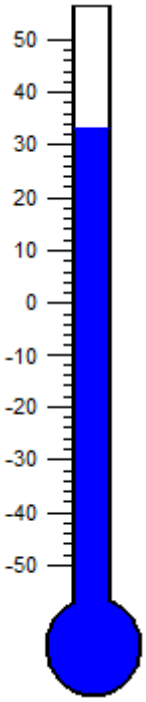

_____ °C

4)

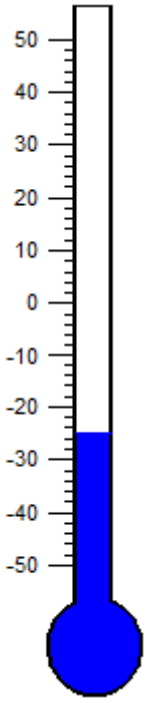

_____ °C

5)

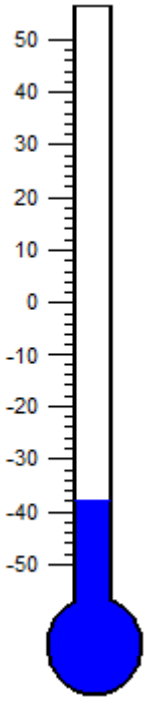

_____ °C

6)

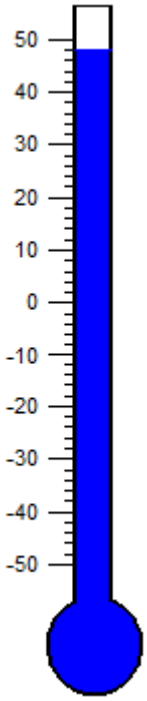

_____ °C

7)

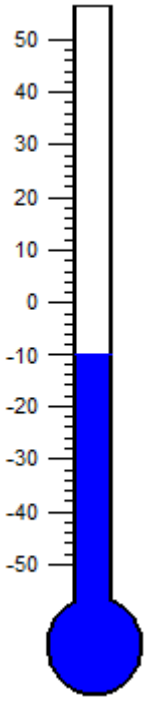

_____ °C

8)

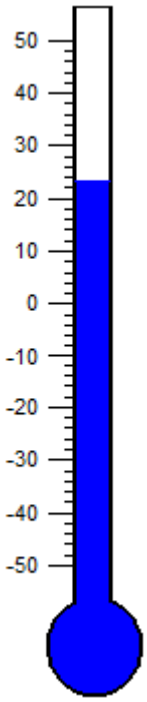

_____ °C

9)

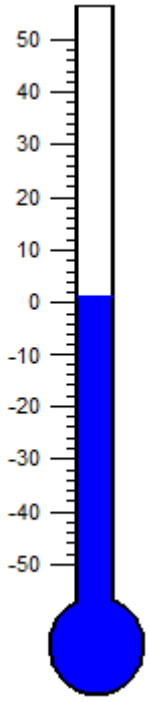

_____ °C

10)

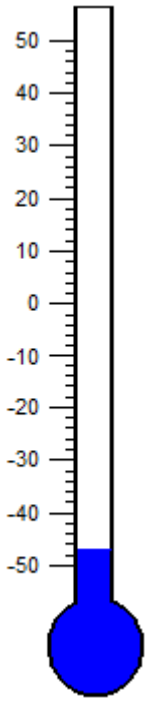

_____ °C

© k8worksheets.com