K8 Worksheets

WS #1

Skip Count - 6s to 12s

1) Count by 6s and write how many safety pins there are altogether.

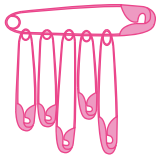

6

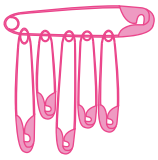

12

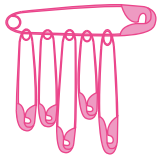

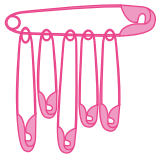

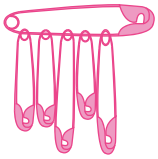

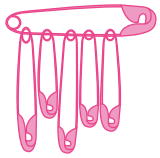

2)

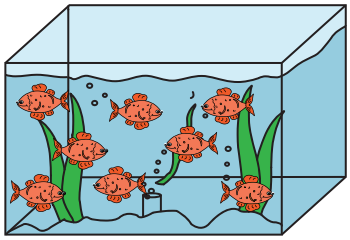

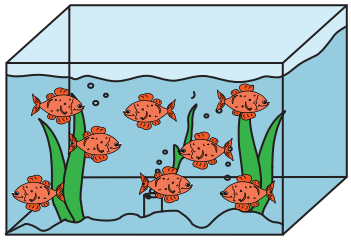

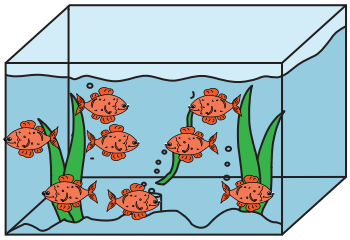

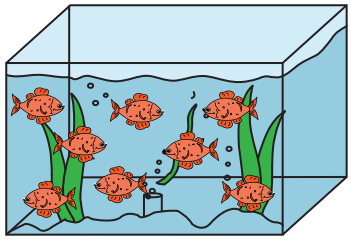

Count by 8s and write how many fish there are in total.

3)

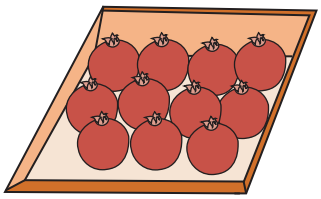

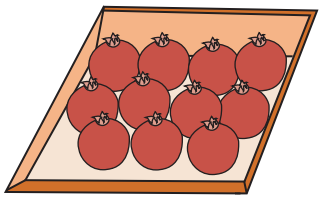

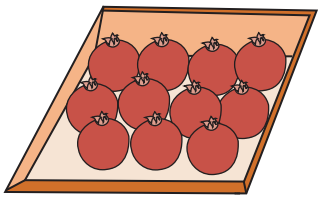

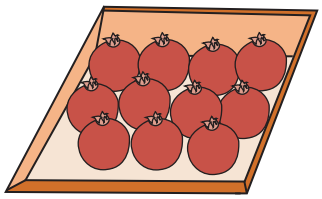

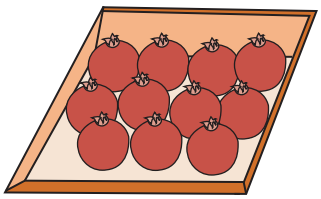

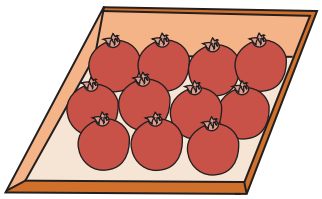

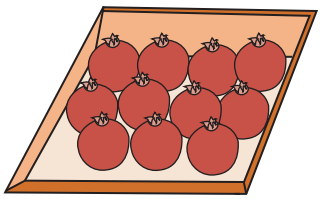

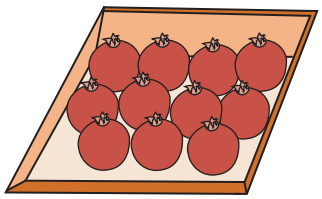

Count by 11s and write how many pomegranates there are.

© k8worksheets.com