K8 worksheets

Perimeter of a Trapezoid

WS #2

Find the perimeter of each trapezoid.

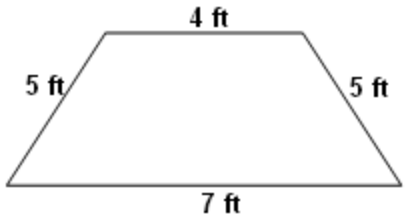

Perimeter = _____

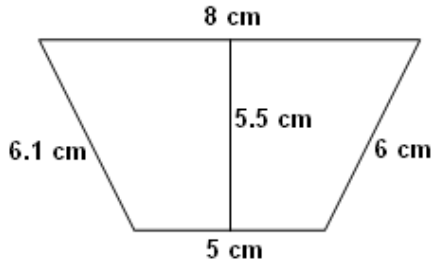

Perimeter = _____

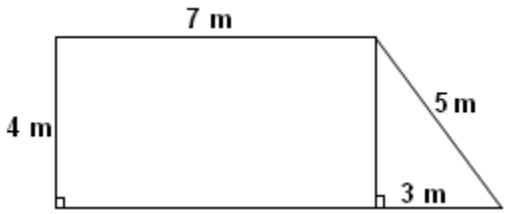

Perimeter = _____

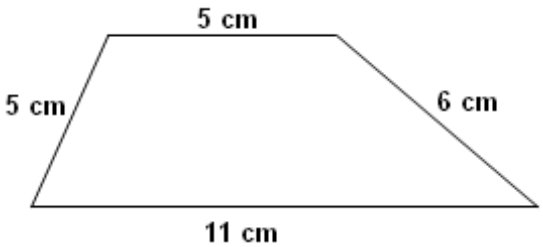

Perimeter = _____

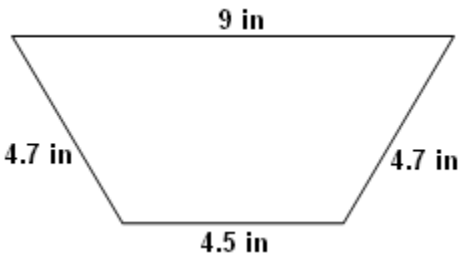

Perimeter = _____

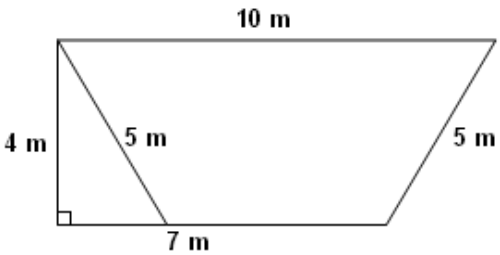

Perimeter = _____

© k8worksheets.com