K8 Worksheets

WS #4

Perimeter of a Rectangle

Find the perimeter of each rectangle.

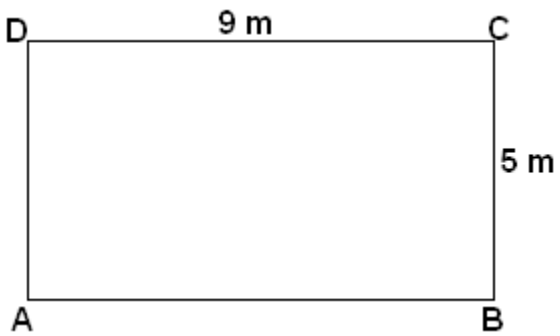

Perimeter = _____

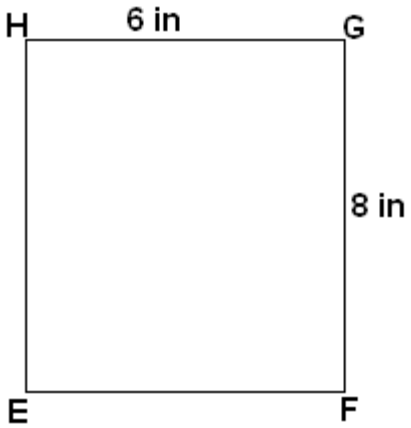

Perimeter = _____

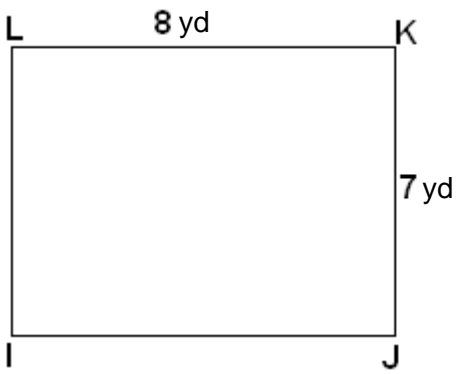

Perimeter = _____

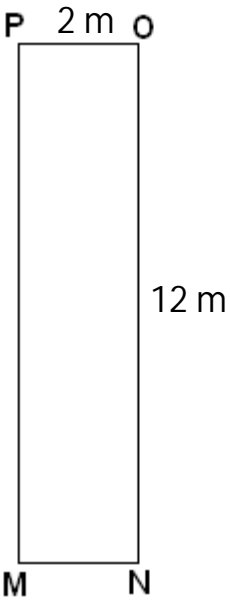

Perimeter = _____

© k8worksheets.com