Circumference of a Circle

Find the circumference of the circle in terms of π for the given radius.

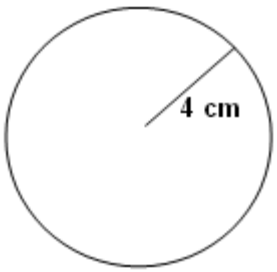 Circumference =	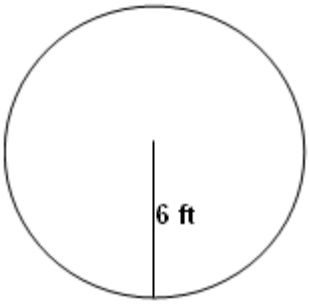 Circumference =
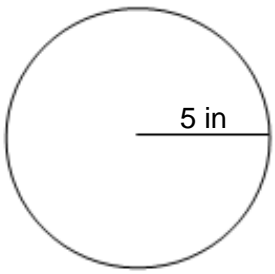 Circumference =	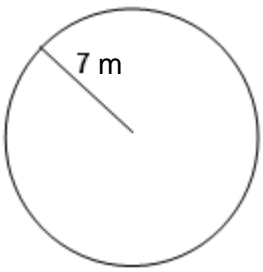 Circumference =
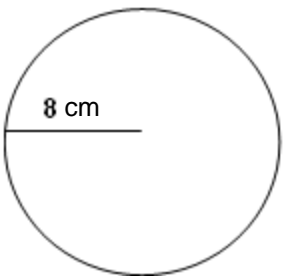 Circumference =	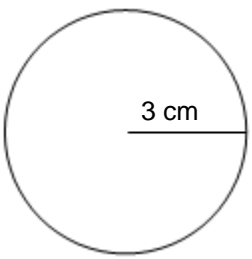 Circumference =

© k8worksheets.com