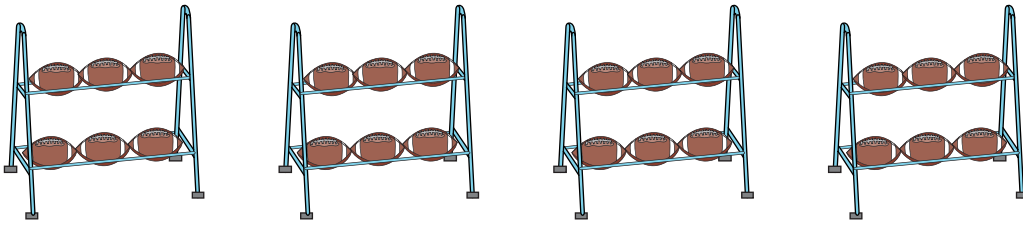


# Equal Groups Multiplication


Complete the multiplication sentence that describes each model.

1)



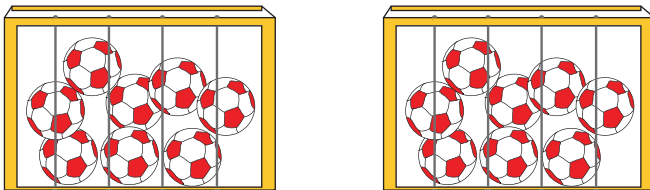
$$4 \times \square = 24$$

2)



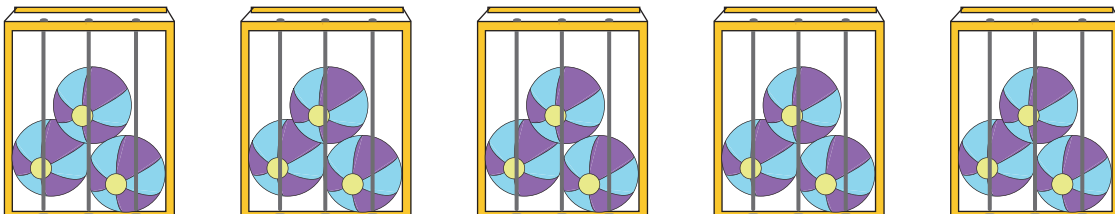
$$\square \times 7 = 49$$

3)




$$2 \times \square = 16$$

4)



$$\square \times 3 = 15$$

5)



$$2 \times \square = 18$$