K8Worksheets

WS #2

Multiplication with Arrays

A) Write a multiplication sentence for each model.

1)

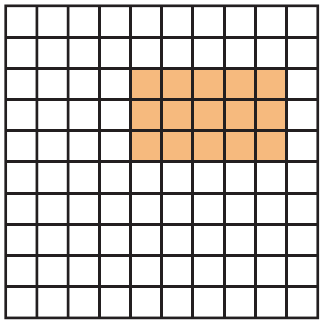

____ × ____ = ____

2)

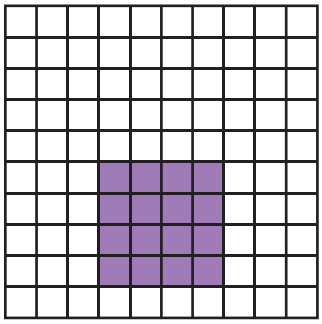

____ × ____ = ____

3)

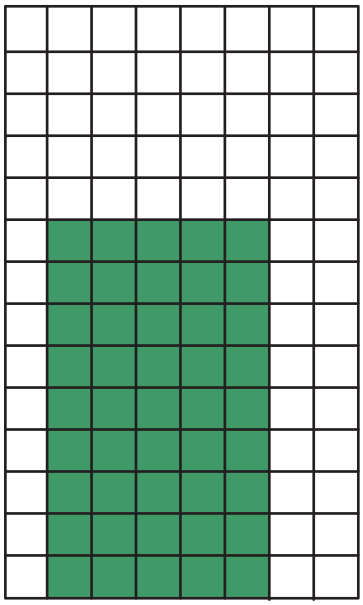

____ × ____ = ____

4)

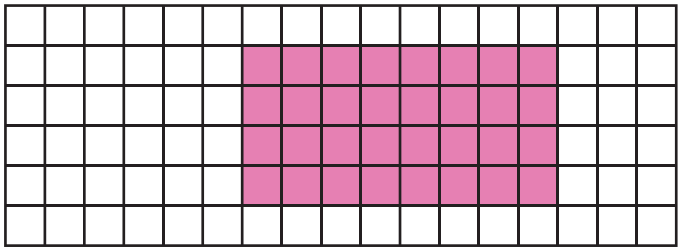

____ × ____ = ____

B) Draw an area model to solve each multiplication sentence.

1)

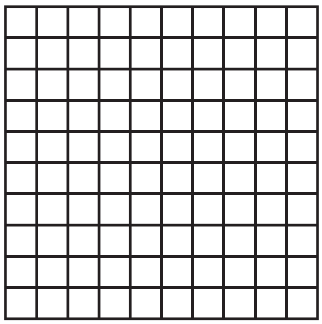

7 × 7 = _____

2)

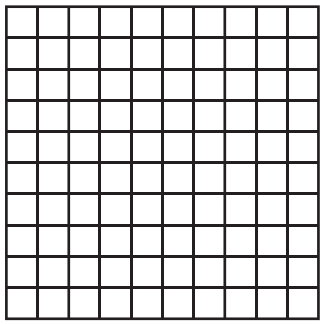

3 × 8 = _____

3)

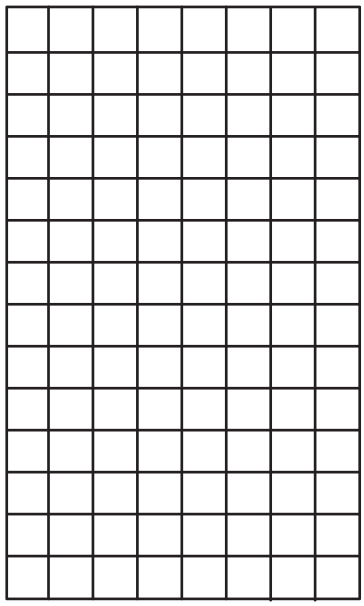

8 × 6 = _____

4)

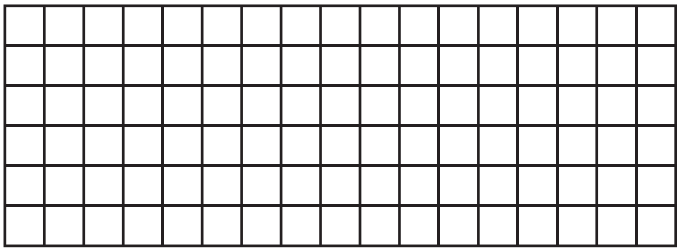

2 × 9 = _____

© k8worksheets.com