K8Worksheets

# *Counting Pennies, Nickels, and Dimes*

WS #1

Count the coins and write the total amount.

| | | |
|---|---|---|
| 1) | 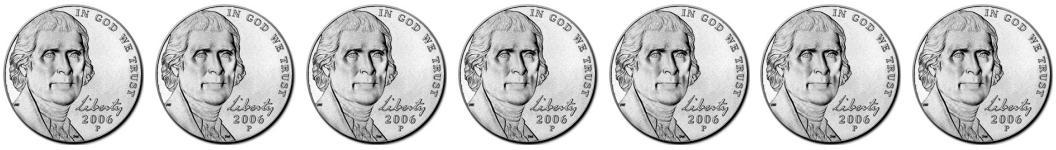 | _____ ¢ |
| 2) | 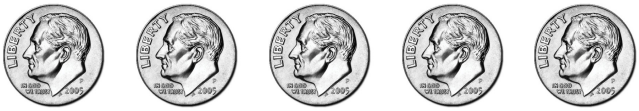 | _____ ¢ |
| 3) | 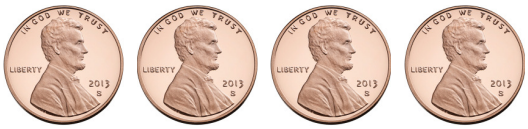 | _____ ¢ |
| 4) | 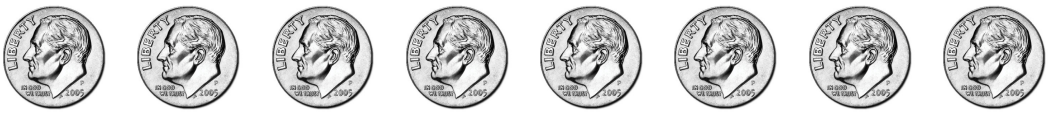 | _____ ¢ |

5) 3 dimes = _____ ¢

6) 10 nickels = _____ ¢

7) Monica had 5 nickels in her wallet. How much money did she have?

_____ ¢

8) If an apple costs 40 ¢, how many dimes do you need to buy it?

_____ dimes

© k8worksheets.com