K8Worksheets

WS #3

Fewest Coins and Bills

Write the minimum number of coins and bills that make each given value.

$14.26	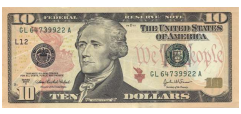	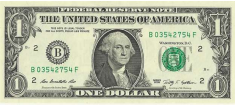	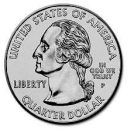	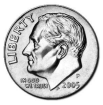	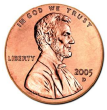

$22.35	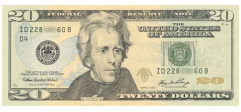	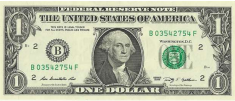	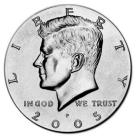	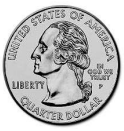	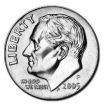

$31.40	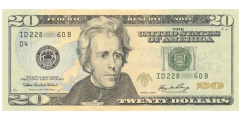	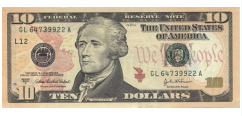	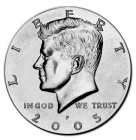	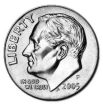	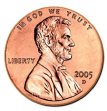

$27.82	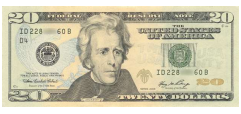	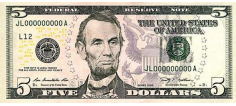	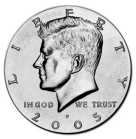	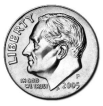	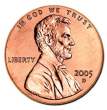

$38.75	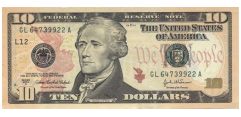	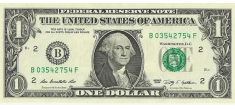	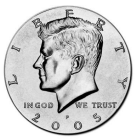	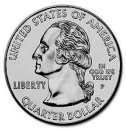	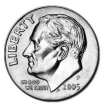

© k8worksheets.com