K8Worksheets

WS #2

Fewest Coins and Bills

Write the minimum number of coins and bills that make each given value.

$18.30	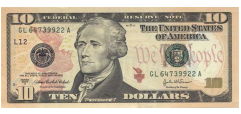	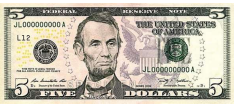	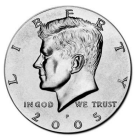	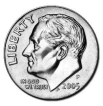	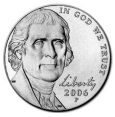

$32.40	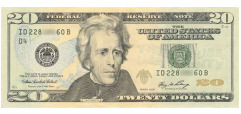	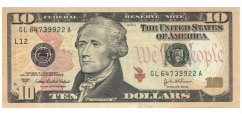	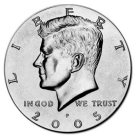	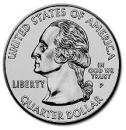	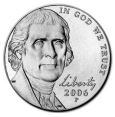

$25.75	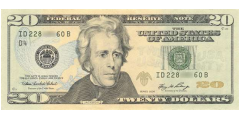	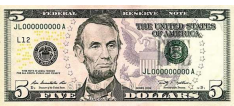	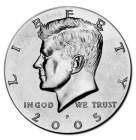	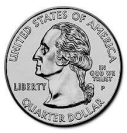	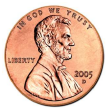

$59.11	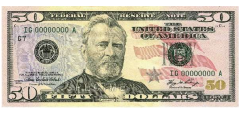	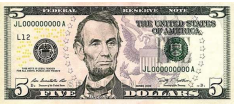	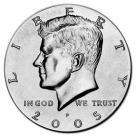	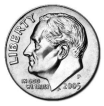	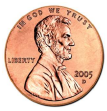

$8.62	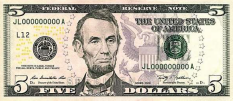	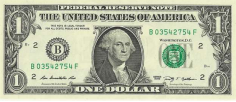	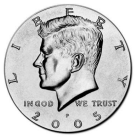	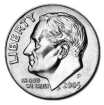	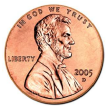

© k8worksheets.com