K8Worksheets

WS #1

Fewest Coins and Bills

Write the minimum number of coins and bills that make each given value.

$9.50	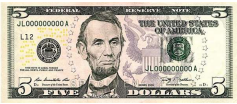	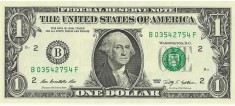	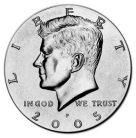	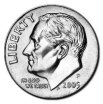	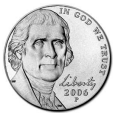

$21.20	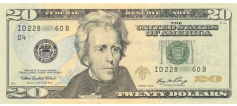	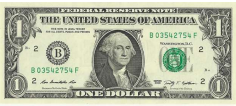	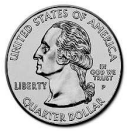	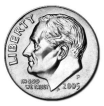	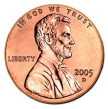

$16.42	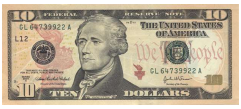	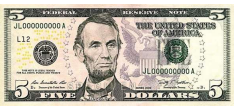	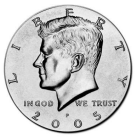	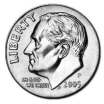	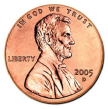

$50.25	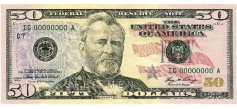	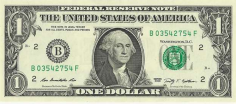	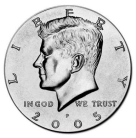	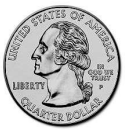	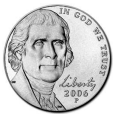

$36.80	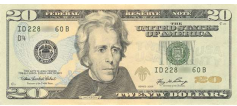	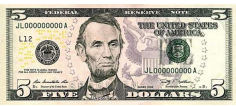	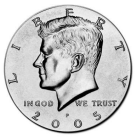	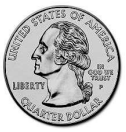	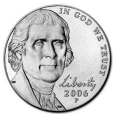

© k8worksheets.com