K8Worksheets

WS #3

Fewest Coins

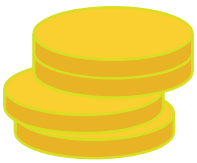

Write the minimum number of coins that make each given value.

	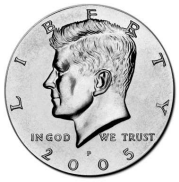	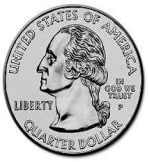	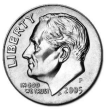	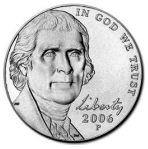	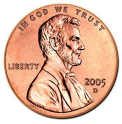
$2.88					
$1.26					
$3.65					
$0.92					
$4.10					

© k8worksheets.com