K8Worksheets

WS #2

Fewest Coins

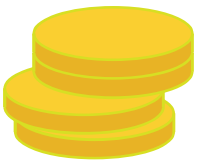

Write the minimum number of coins that make each given value.

	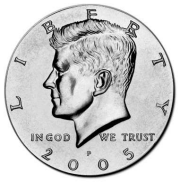	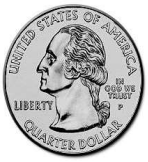	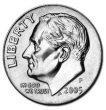	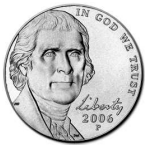	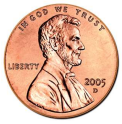
$4.23					
$3.55					
$1.60					
$2.95					
$0.79					

© k8worksheets.com