K8Worksheets

WS #1

Fewest Coins

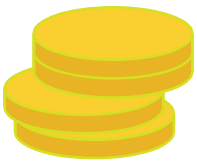

Write the minimum number of coins that make each given value.

	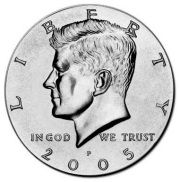	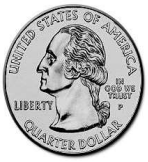	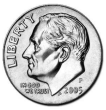	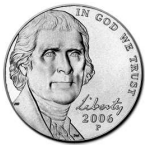	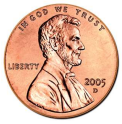
$5.10					
$3.75					
$2.32					
$1.85					
$4.05					

© k8worksheets.com