K8Worksheets

Comparing and Ordering Money

WS #1

Shirley and her friends went to a store to buy pencils. Use <, >, or = symbols to compare the money in their pouches.

1) Shirley has $ _____

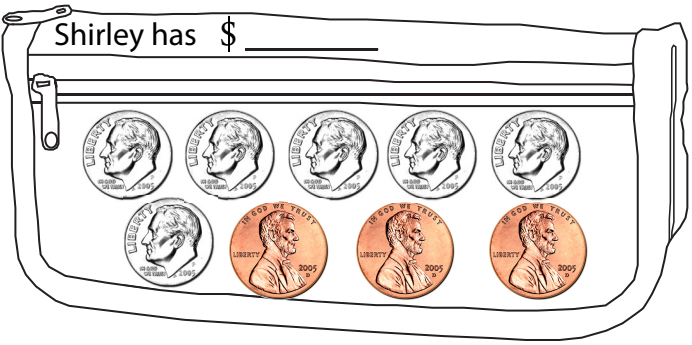

Nancy has $ _____

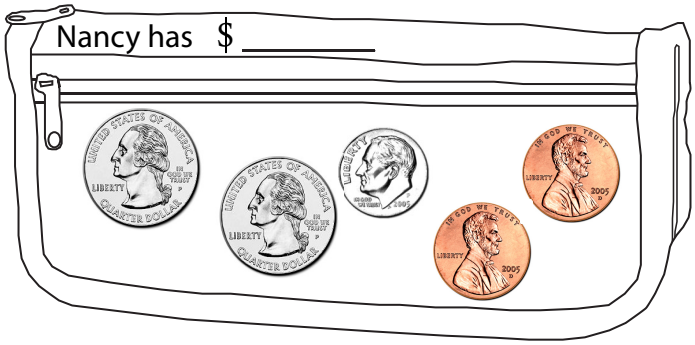

2) Linda has $ _____

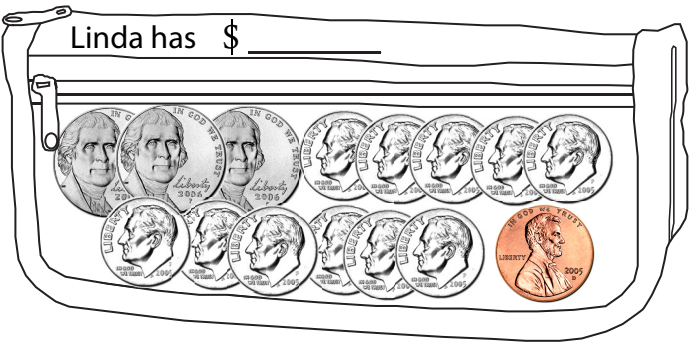

Susan has $ _____

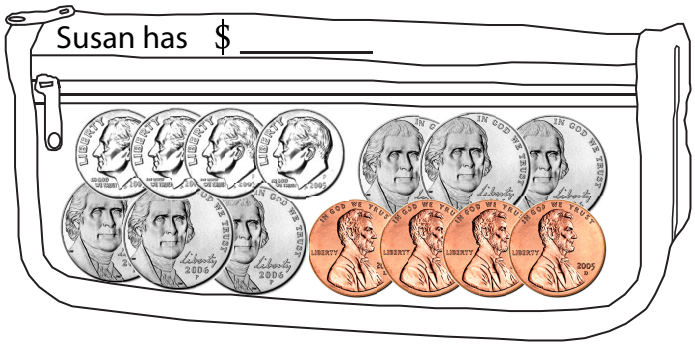

3) Amy has $ _____

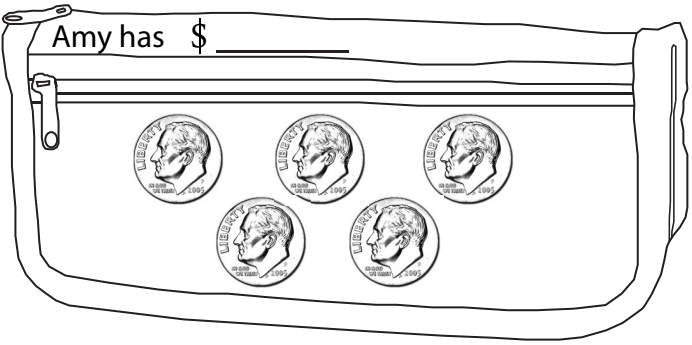

Rose has $ _____

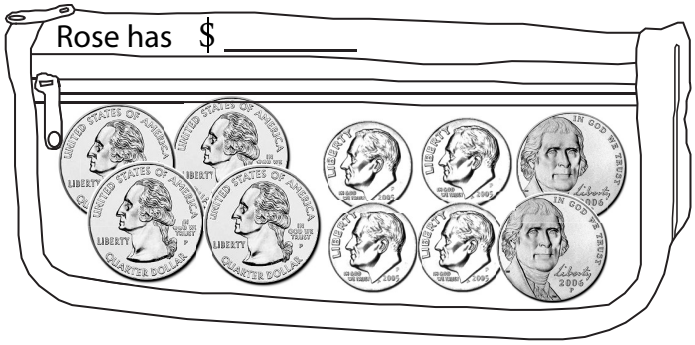

4) Angela has $ _____

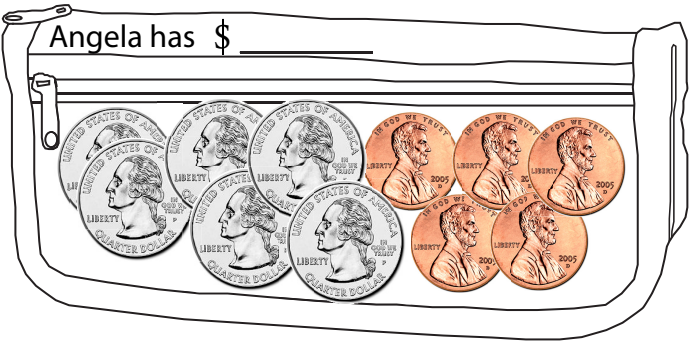

Jenifer has $ _____

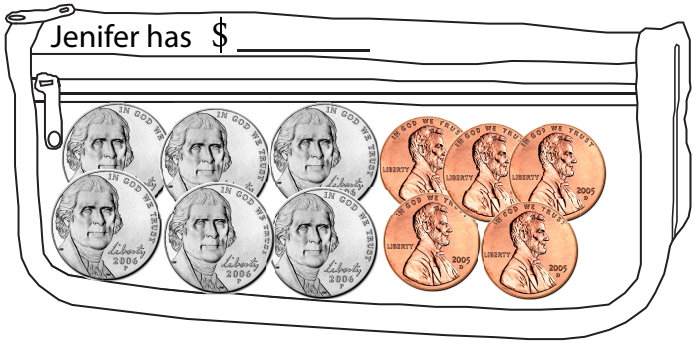

5) Who has the most money in their pouch? _____

6) Who has the least money in their pouch? _____

7) Compare the amounts in the pouches and arrange them from least to greatest.

_____

© k8worksheets.com