K8Worksheets

Counting Coins

WS #3

Count the coins in each set and write the total value in dollars.

1) 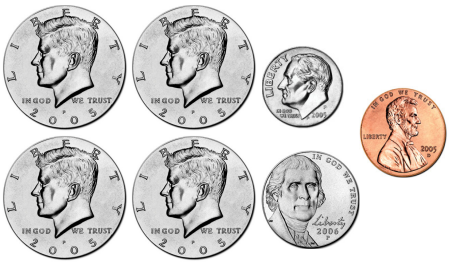

$ _____

2) 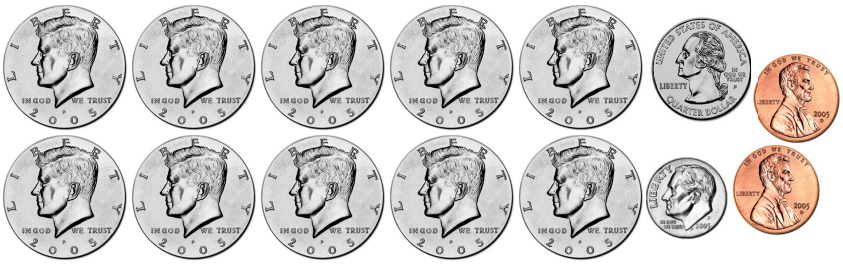

$ _____

3) 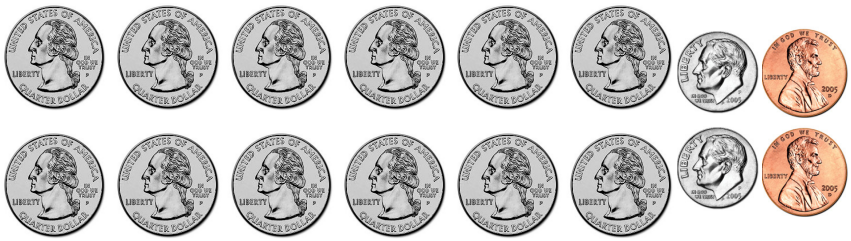

$ _____

4) 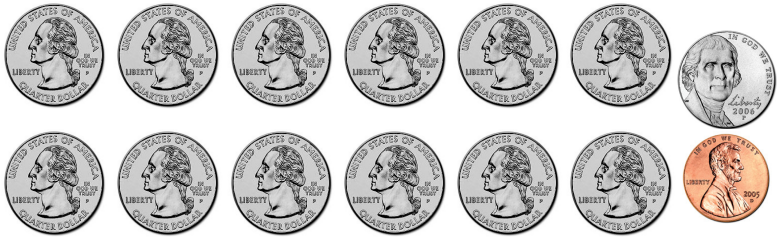

$ _____

5) Kevin has 5 quarters, 4 nickels, and 2 half dollars. which product could he buy with that money?

_____

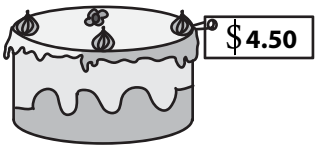

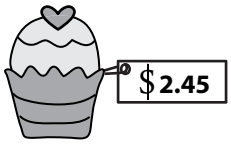

6)

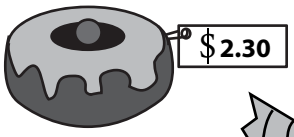

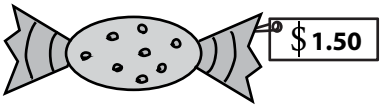

Jose bought a chocolate with 4 quarters, 6 nickels, and some dimes. How many dimes did he have?

_____ dimes

© k8worksheets.com