K8Worksheets

# Counting Coins

WS #2

Count the coins in each set and write the total value in dollars.

1) 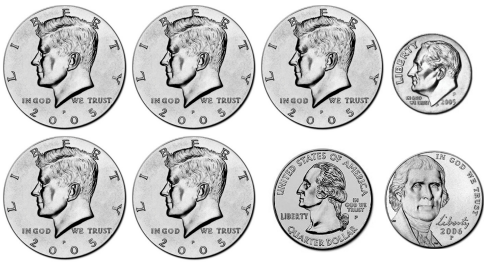

$ _____

2) 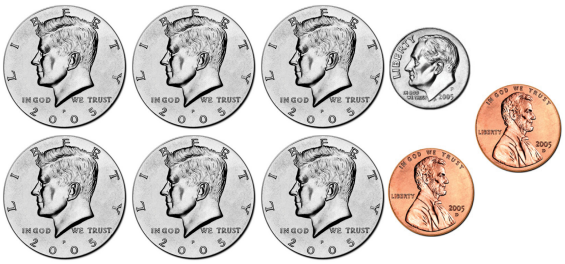

$ _____

3) 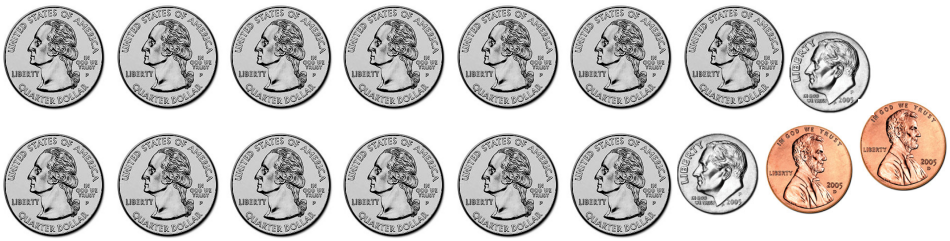

$ _____

4) 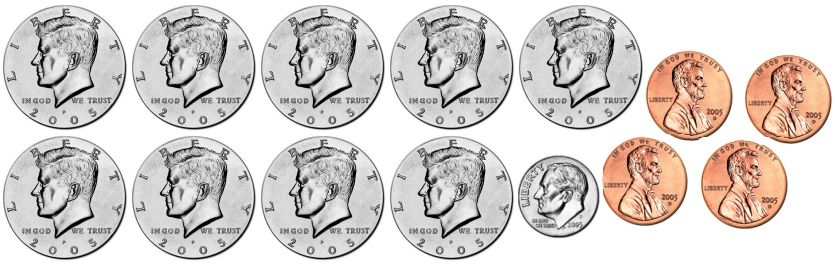

$ _____

5) Lisa has 2 dimes, a nickel, and a quarter.
Which product could she buy with that money?

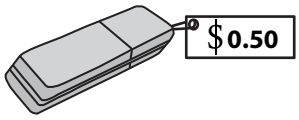


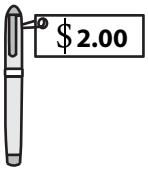


_____

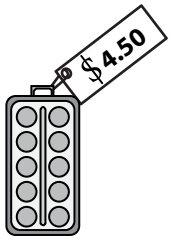


6)

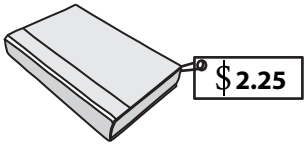

Carol bought a book with 4 nickels, 3 dimes, and some quarters. How many quarters did she have?

_____ quarters

© k8worksheets.com