K8Worksheets

Counting Coins

WS #1

Count the coins in each set and write the total value in dollars.

1) 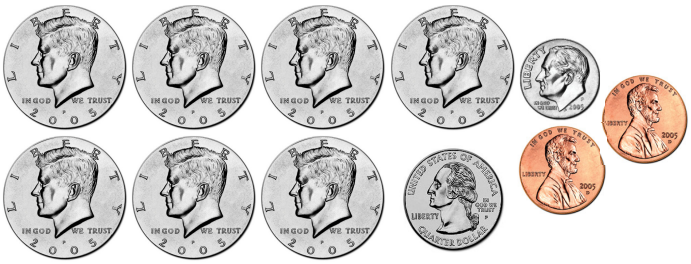

$ _____

2) 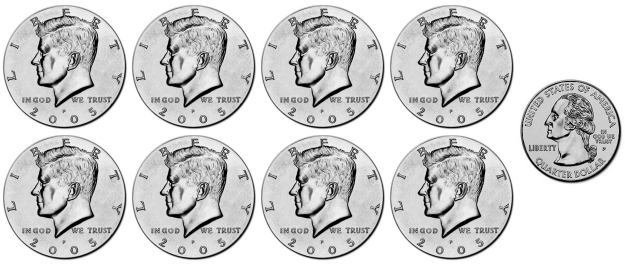

$ _____

3) 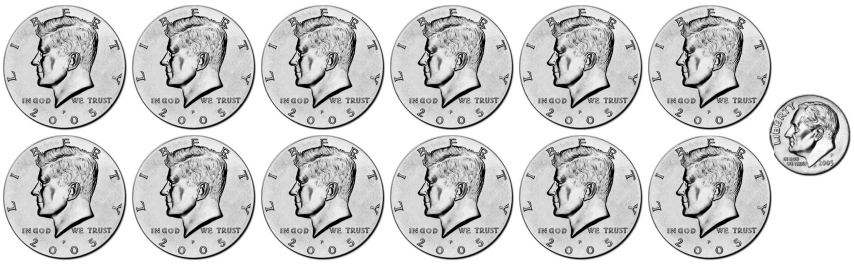

$ _____

4) 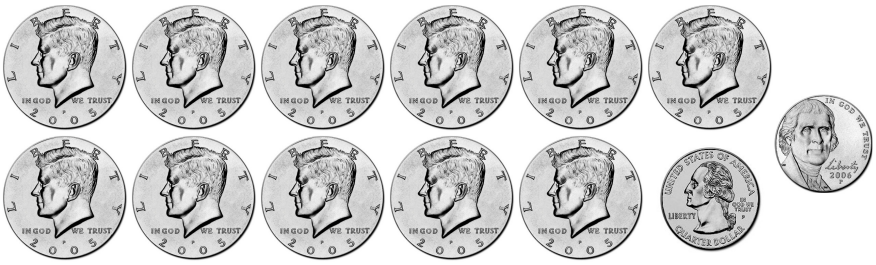

$ _____

5)

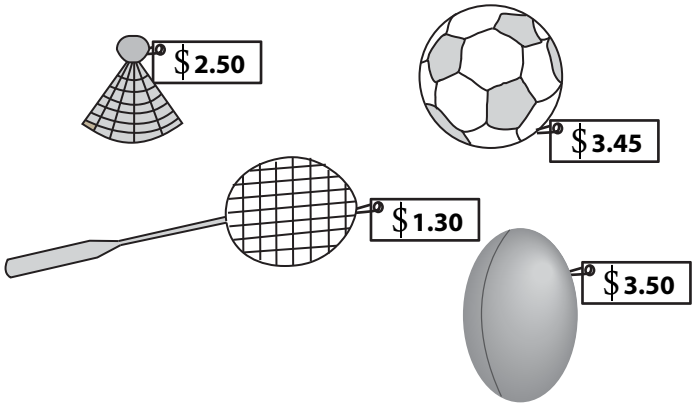

Vicki has 3 quarters, 4 nickels, and 5 half dollars. Which product could he buy with that money?

_____

6) Harry bought a racket with 3 quarters, 4 dimes, and some nickels. How many nickels did he have?

_____nickels

© k8worksheets.com