K8Worksheets

Counting Coins

WS #3

Count the coins in each set and write the total value in cents.

1) 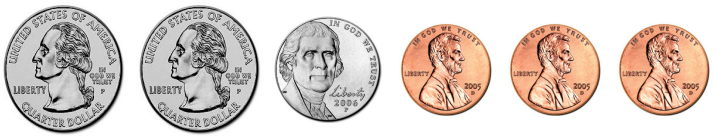 _____ ¢

2) 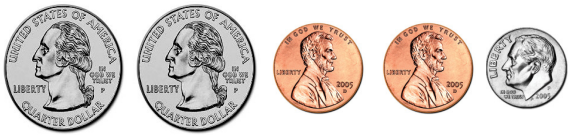 _____ ¢

3) 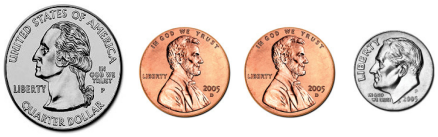 _____ ¢

4) 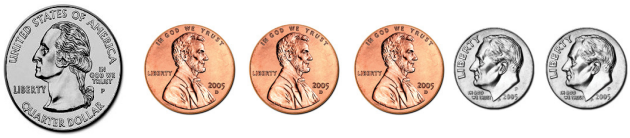 _____ ¢

5) James has 4 nickels, 2 quarters, and 1 dime. How much money does he have?

_____ ¢

6) Paul bought a honey with 2 nickels, 1 quarter, and 3 dimes. How much did the honey cost?

_____ ¢

© k8worksheets.com