K8Worksheets

Identifying Fractions

WS #2

Write what fraction of each shape is shaded.

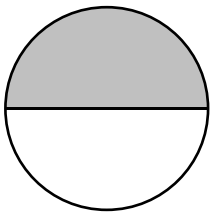 Fraction:_____	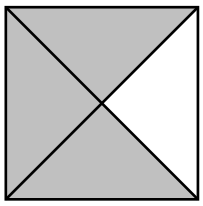 Fraction:_____	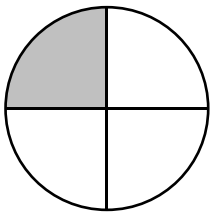 Fraction: _____
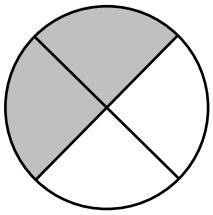 Fraction: _____	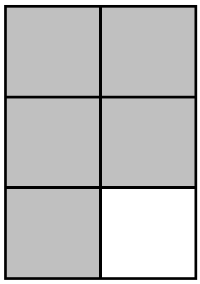 Fraction: _____	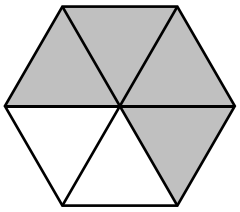 Fraction: _____
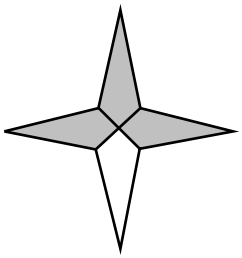 Fraction: _____	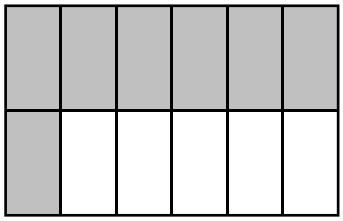 Fraction: _____	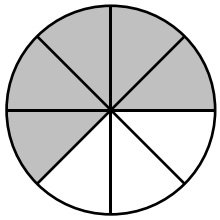 Fraction: _____
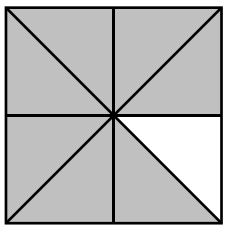 Fraction: _____	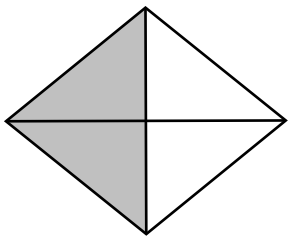 Fraction: _____	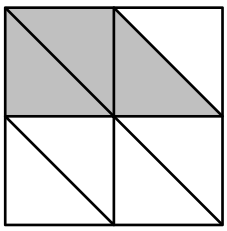 Fraction: _____

© k8worksheets.com