K8Worksheets

Identifying Fractions

WS #2

Color the model to represent each fraction.

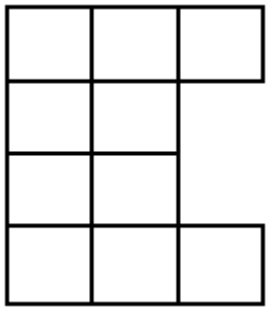 Fraction: $\frac{7}{10}$	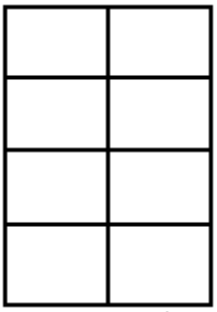 Fraction: $\frac{3}{8}$	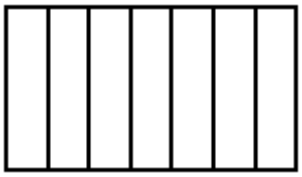 Fraction: $\frac{5}{7}$
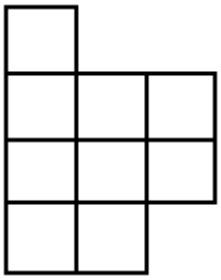 Fraction: $\frac{5}{9}$	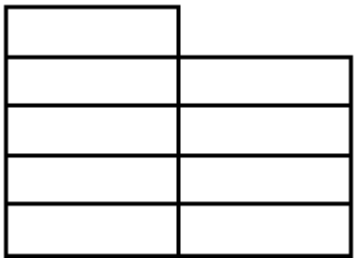 Fraction: $\frac{4}{9}$	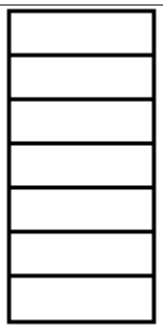 Fraction: $\frac{4}{7}$
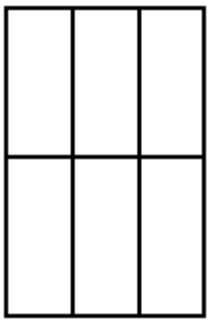 Fraction: $\frac{1}{6}$	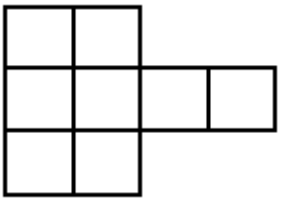 Fraction: $\frac{3}{8}$	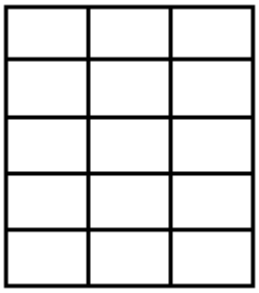 Fraction: $\frac{11}{15}$
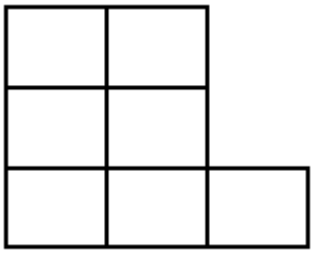 Fraction: $\frac{6}{7}$	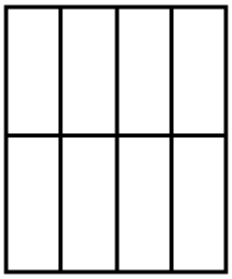 Fraction: $\frac{5}{8}$	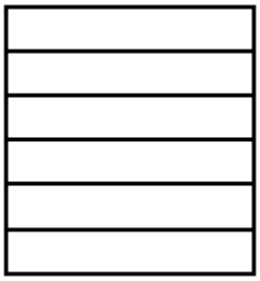 Fraction: $\frac{5}{6}$

© k8worksheets.com