K8Worksheets

Fractions on a Number Line

Complete the number line with appropriate fractions.

1)

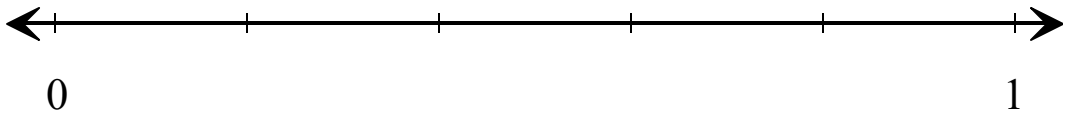

2)

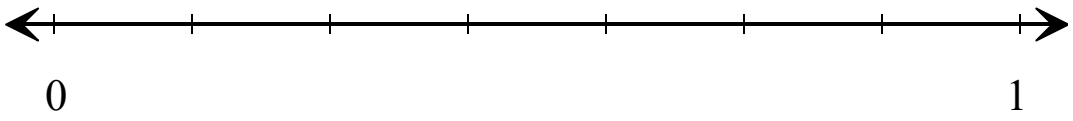

3)

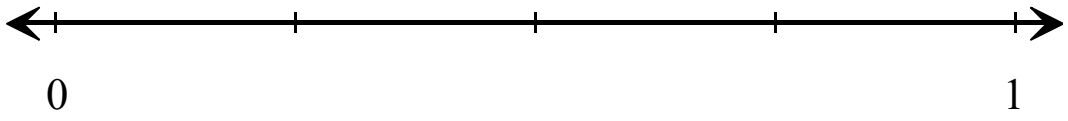

4)

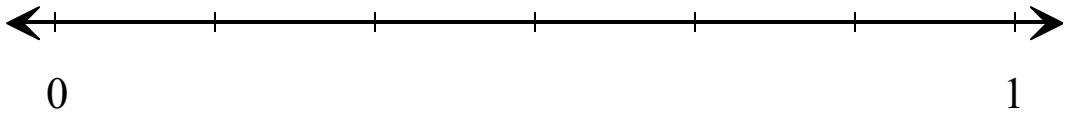

5)

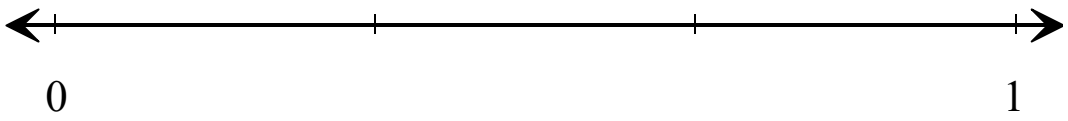

© k8worksheets.com