K8Worksheets

Missing Fractions

What fractions do the letters in each number line represent?

1)

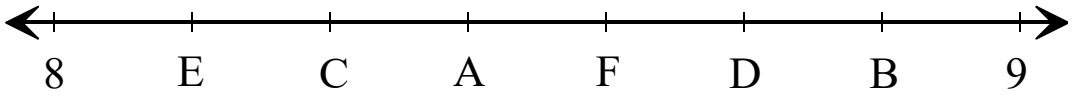

A = _____	B = _____	C = _____
D = _____	E = _____	F = _____

2)

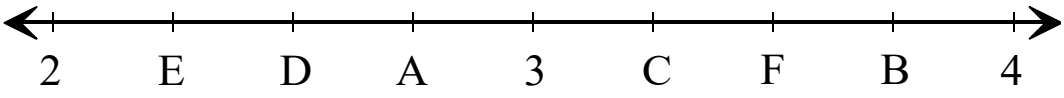

A = _____	B = _____	C = _____
D = _____	E = _____	F = _____

3)

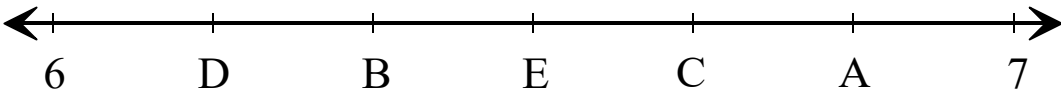

A = _____	B = _____	C = _____
D = _____	E = _____	

4)

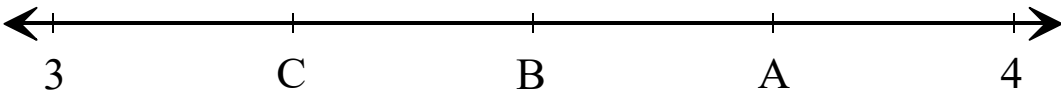

A = _____	B = _____	C = _____

© k8worksheets.com