K8Worksheets

Fractions of a Set

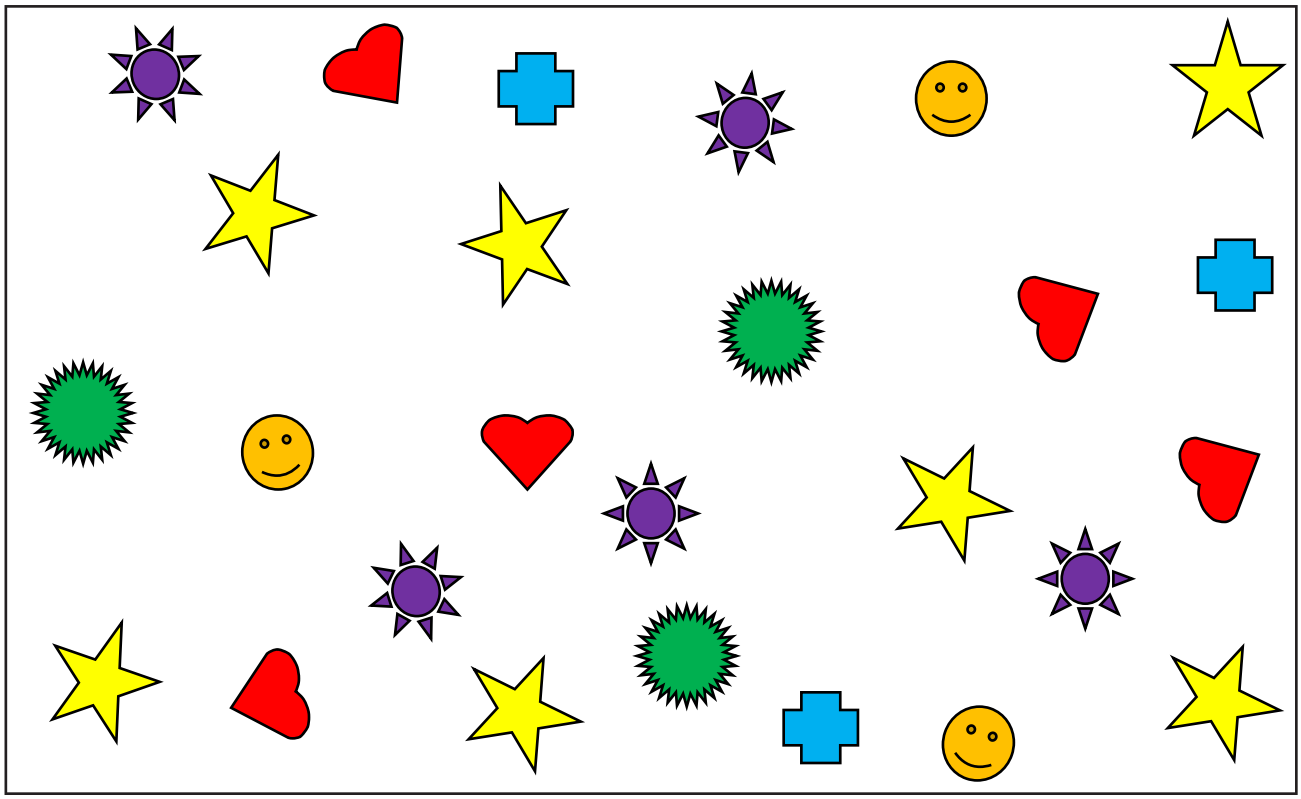

What fraction of the shapes are 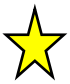 ?

What fraction of the shapes are 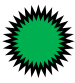 ?

What fraction of the shapes are red?

What fraction of the shapes are not purple?

What fraction of the shapes are not green?

What fraction of the shapes are blue?

What fraction of the shapes are 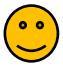 ?

What fraction of the shapes are 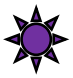 ?

© k8worksheets.com