K8Worksheets

Types of Angles

WS #3

Draw an angle for each type.

An obtuse angle, ∠A

A straight angle, ∠B

A right angle, ∠C

An acute angle, ∠D

A reflex angle, ∠E

An obtuse angle, ∠F

A straight angle, ∠G

A right angle, ∠H

A reflex angle, ∠I

© k8worksheets.com