K8 Worksheets

Count and Add

WS #1

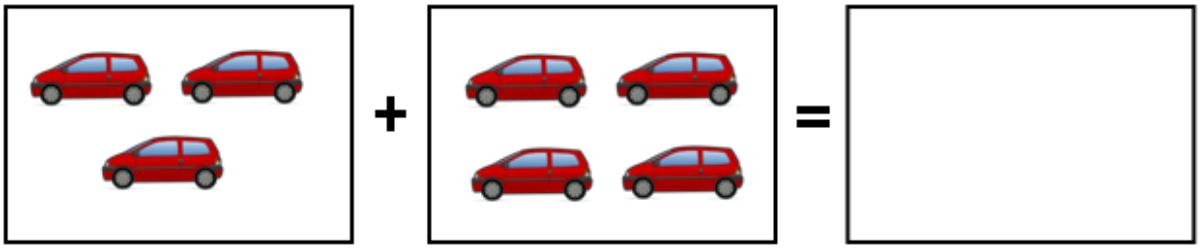

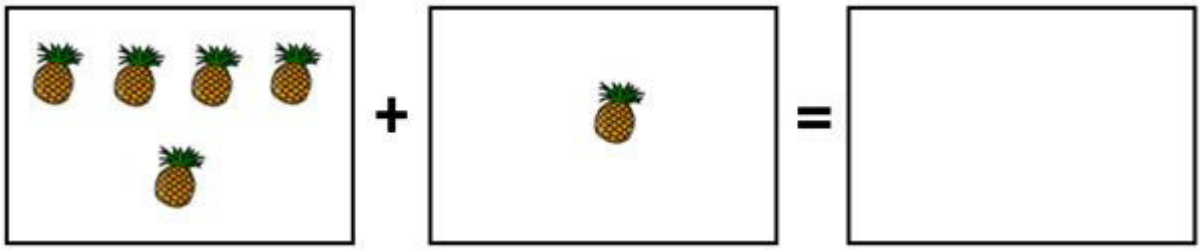

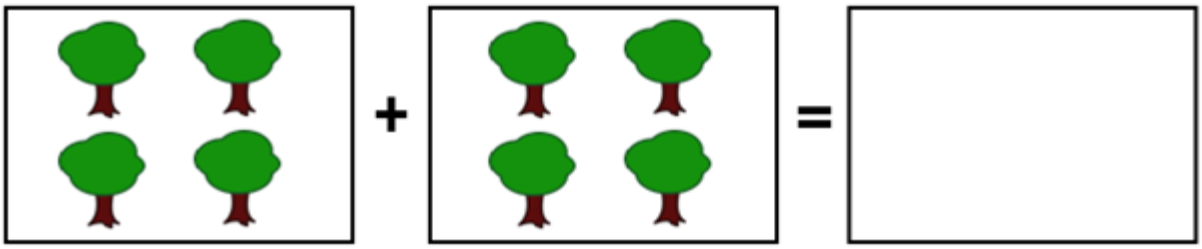

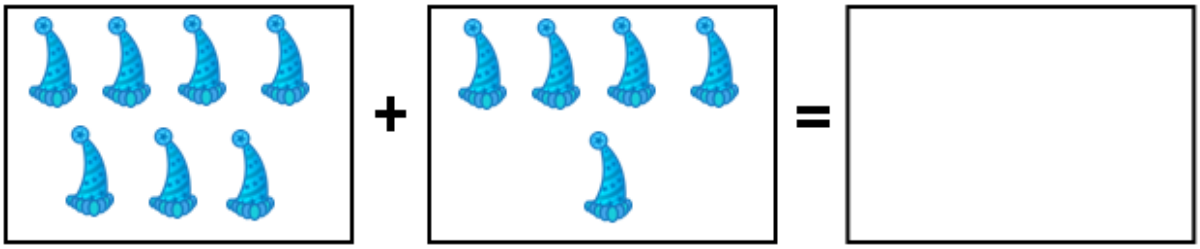

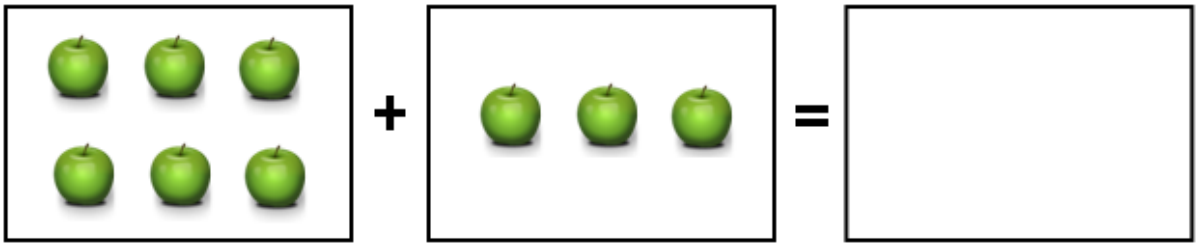

Count the pictures in each set and write the total.

© k8worksheets.com