K8Worksheets

Name of Solid Shapes

WS #1

A) Choose the correct name of each shape.

1)

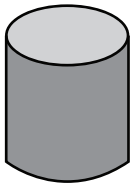

- ☐ Rectangular prism
- ☐ Cylinder
- ☐ Cone

2)

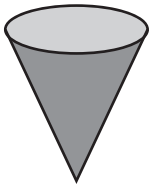

- ☐ Pyramid
- ☐ Sphere
- ☐ Cone

3)

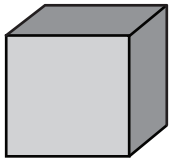

- ☐ Cube
- ☐ Rectangular prism
- ☐ Cylinder

4)

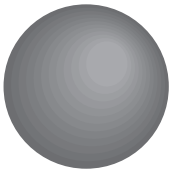

- ☐ Cylinder
- ☐ Sphere
- ☐ Cube

5)

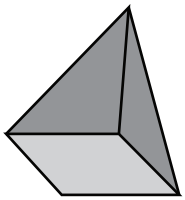

- ☐ Rectangular prism
- ☐ Cylinder
- ☐ Pyramid

6)

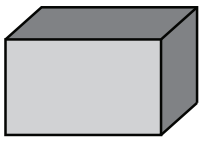

- ☐ Cube
- ☐ Rectangular prism
- ☐ Cone

B) Choose the correct choice that best describes each object.

1)

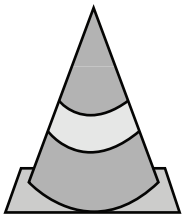

- ☐ Pyramid
- ☐ Cylinder
- ☐ Cone

2)

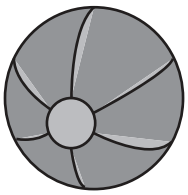

- ☐ Sphere
- ☐ Cube
- ☐ Cylinder

3)

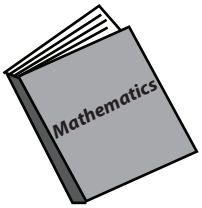

- ☐ Rectangular prism
- ☐ Cube
- ☐ Pyramid

4)

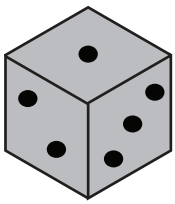

- ☐ Cone
- ☐ Rectangular prism
- ☐ Cube

5)

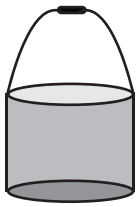

- ☐ Cone
- ☐ Cylinder
- ☐ Sphere

6)

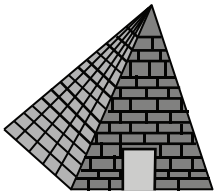

- ☐ Pyramid
- ☐ Rectangular prism
- ☐ Cone

© k8worksheets.com