K8Worksheets

WS #1

Sorting 2D and 3D Shapes

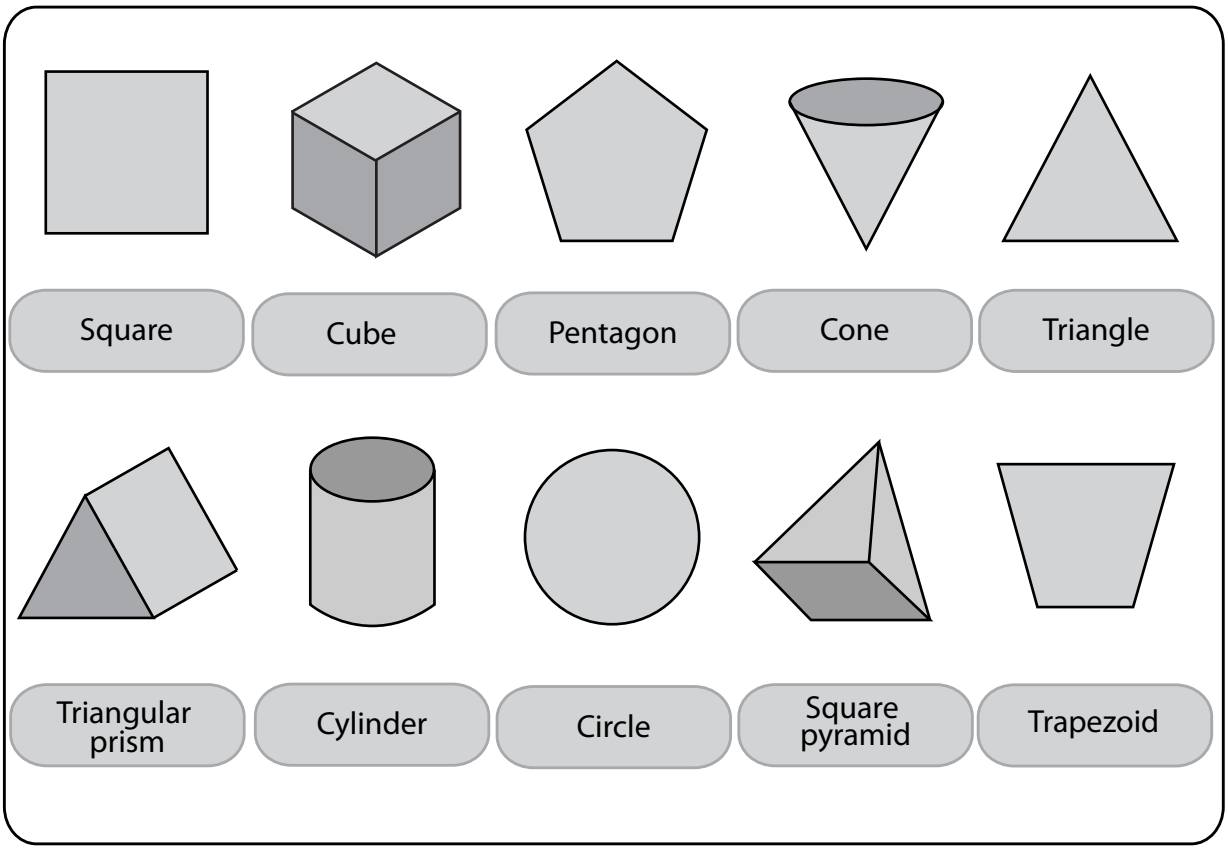

Sort each shape in the box as 2D or 3D and write it in the appropriate column.

2D Shapes	3D Shapes
1) ----------	1) ----------
2) ----------	2) ----------
3) ----------	3) ----------
4) ----------	4) ----------
5) ----------	5) ----------

© k8worksheets.com