K8Worksheets

Sides and Corners

Complete the table.

	Shapes	Names	Number of sides	Number of corners
1	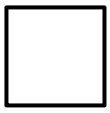			
2	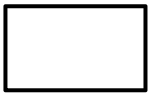			
3	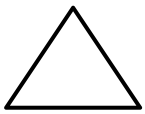			
4	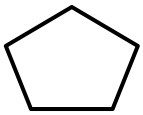			
5	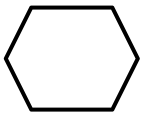			
6	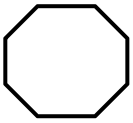			
7	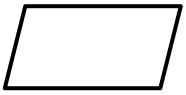			
8	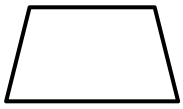			
9	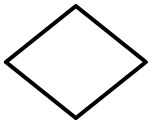			
10	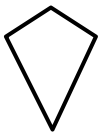			

© k8worksheets.com