Shapes - Sides

Fill up the blanks.

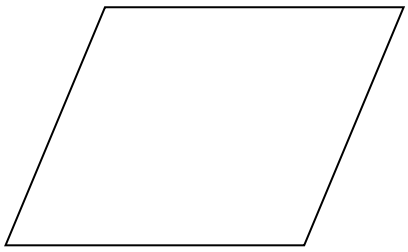

Parallelogram has _____ sides.

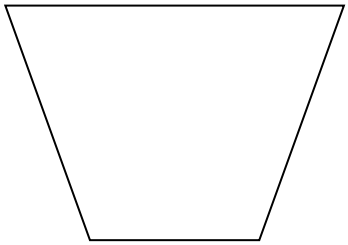

Trapezoid has _____ sides.

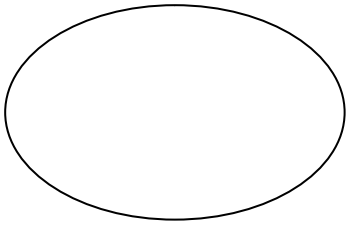

Oval has _____ sides.

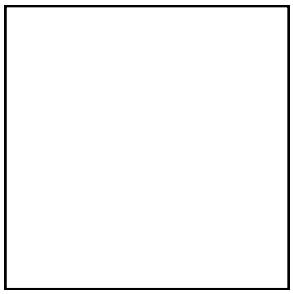

Square has _____ sides.

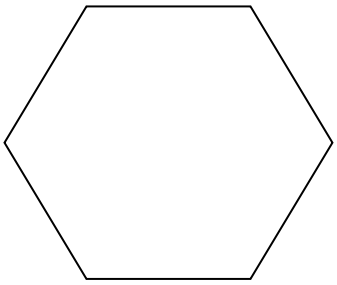

Hexagon has _____ sides.

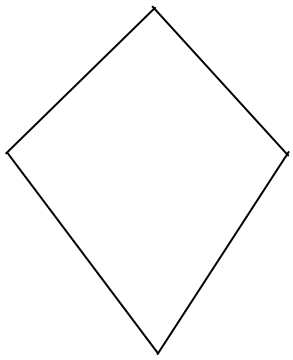

Kite has _____ sides.

© k8worksheets.com